Ohio | Department of Education

Ohio's Diagnostic Assessments

GRADE 2 MATHEMATICS

Student Booklet

SCREENER

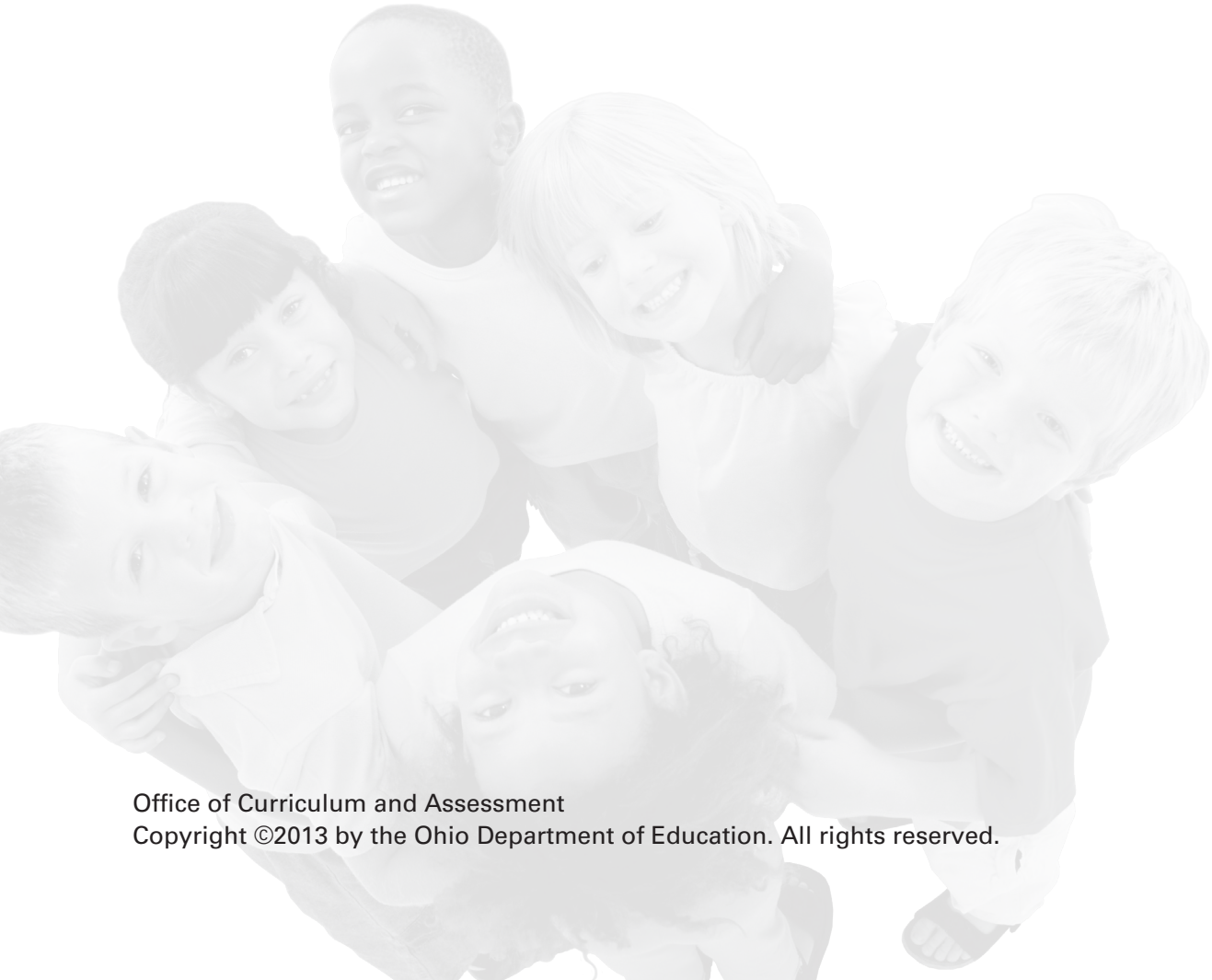

Office of Curriculum and Assessment

Copyright ©2013 by the Ohio Department of Education. All rights reserved.

The Ohio Department of Education does not discriminate on the basis of race, color, national origin, sex, religion, age, or disability in employment or the provision of services.

Go to the next page

Favorite Fruits

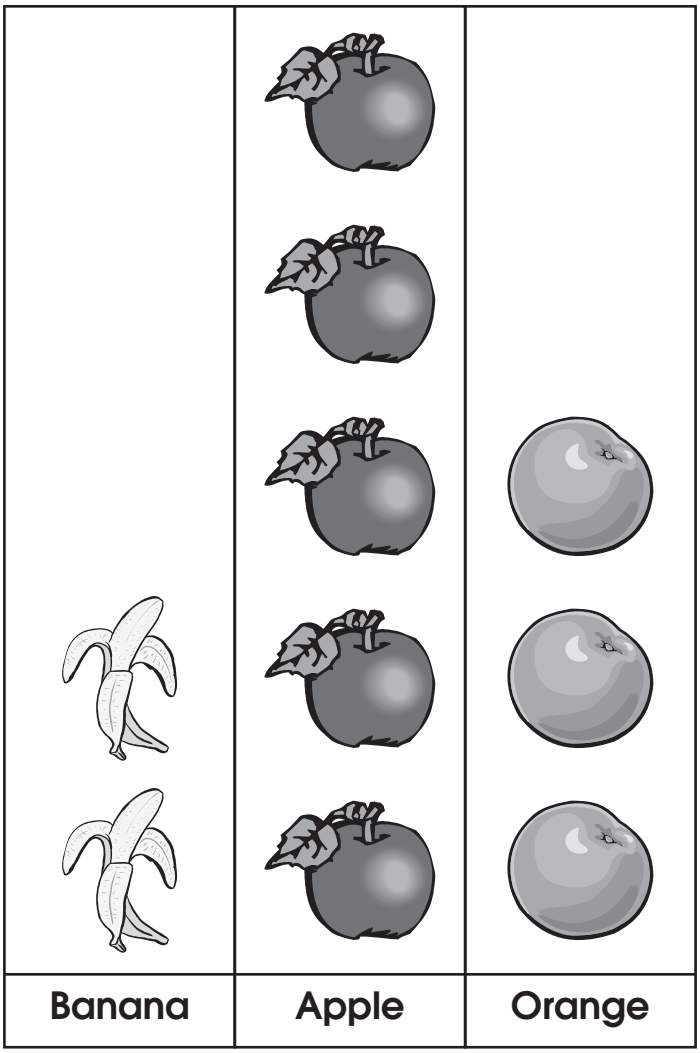

1. Circle the fruit that most students picked.

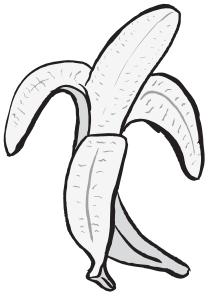

Banana

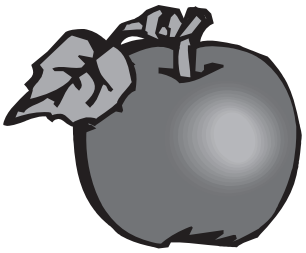

Apple

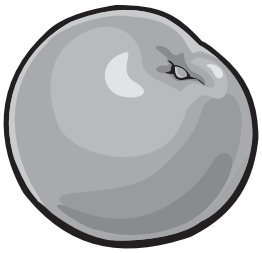

Orange

2. How many students chose banana as their favorite fruit?

_____

3. How many students chose apple as their favorite fruit?

_____

4. How many more children picked apples than oranges?

_____

5. How many children in all put a picture of their favorite fruit on this chart?

_____

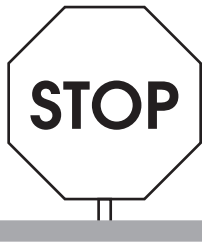

6. Use one of these symbols to compare 42 and 24.

$<$ $>$ $=$

42 24

7. Circle the number that has more tens.

42 38

8.

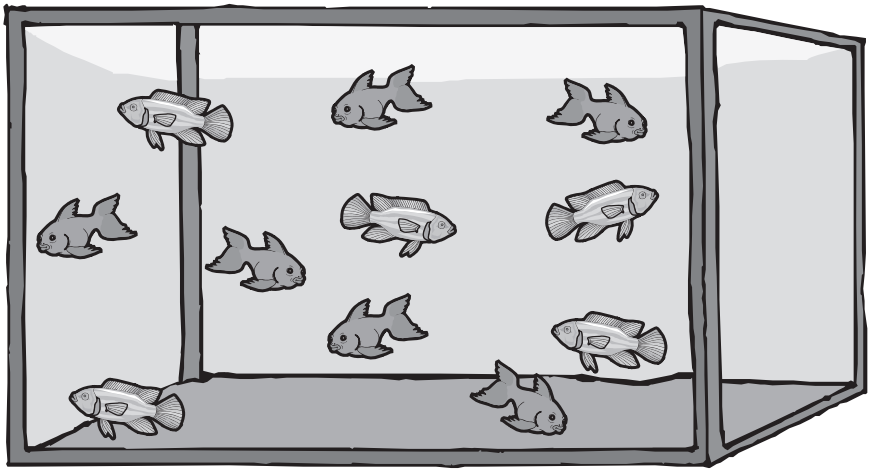

There are 11 fish in this fish tank.

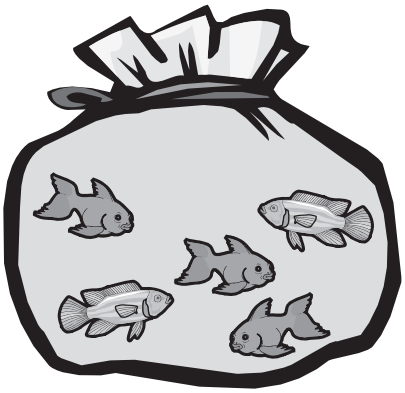

Hank adds these 5 fish to the tank:

A. Write an equation that shows your thinking.

_____

B. What will be the total number of fish in the tank?

_____

9. Henry needs to score 10 points to win a game. He has already scored 4 points.

How many more points does Henry need?

Show your thinking using pictures or an equation here.

Henry needs _____ more points.

10.

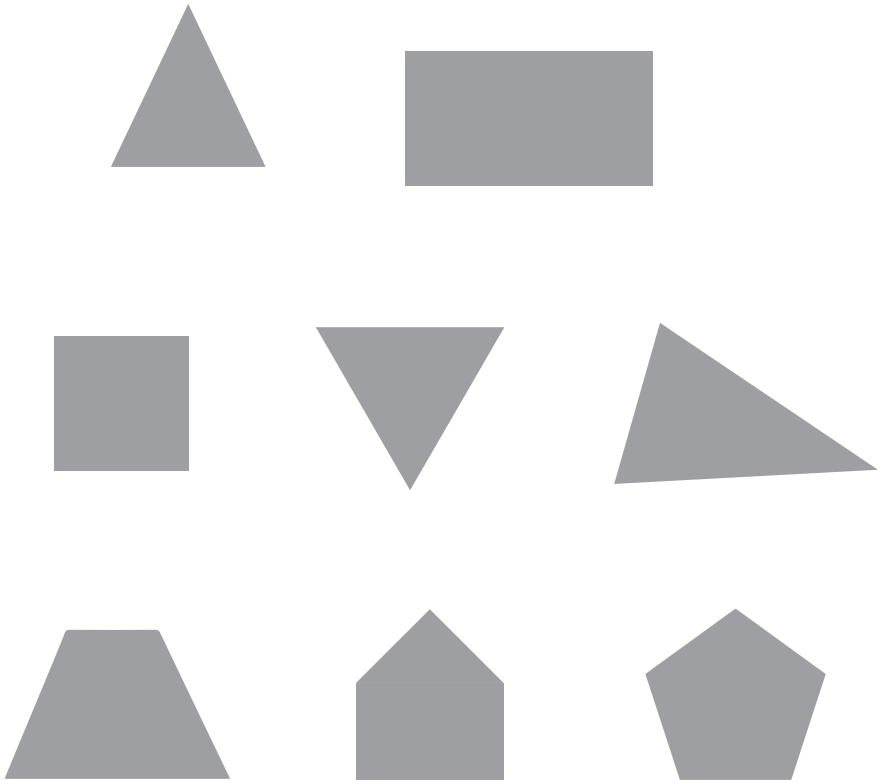

Put an X on all of the triangles.

11.

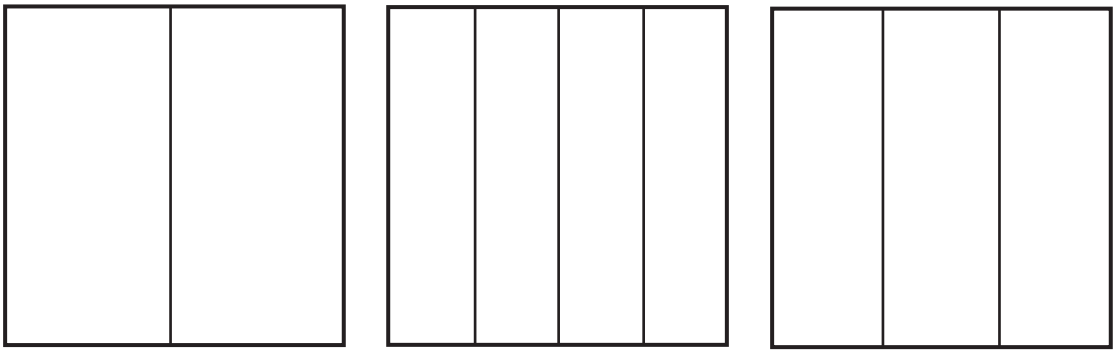

Put an X on the figure that is divided into 2 equal shares.

12. Zora bought 12 apples. She needs 7 apples to bake a pie.

How many apples will she have left after she bakes a pie?

Show your thinking using pictures or an equation.

Zora will have _____ apples left.

13.

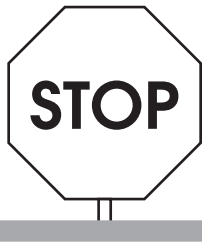

Start with 95 and count to 101. Write these numbers on the lines.

95, _____, _____, _____, _____, _____, _____

14.

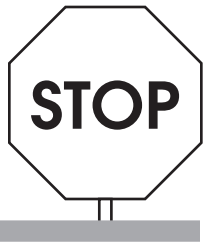

Here is a chart with some missing numbers. Fill in the missing numbers.

1	2	3	4	5	6	7	8	9	10
11	12	13	14	15	16	17	18	19	20
21	22	23	24	25	26	27	28	29	30
31	32	33	34	35	36	37	38	39	40
41	42	43	44	45	46	47	48	49	50
51	52	53	54	55	56	57	58	59	60
61	62	63	64	65	66	67	68	69	70
71	72	73	74	75	76	77	78	79	