Ohio | Department of Education

Ohio's Diagnostic Assessments

GRADE K MATHEMATICS

Student Booklet

SCREENER

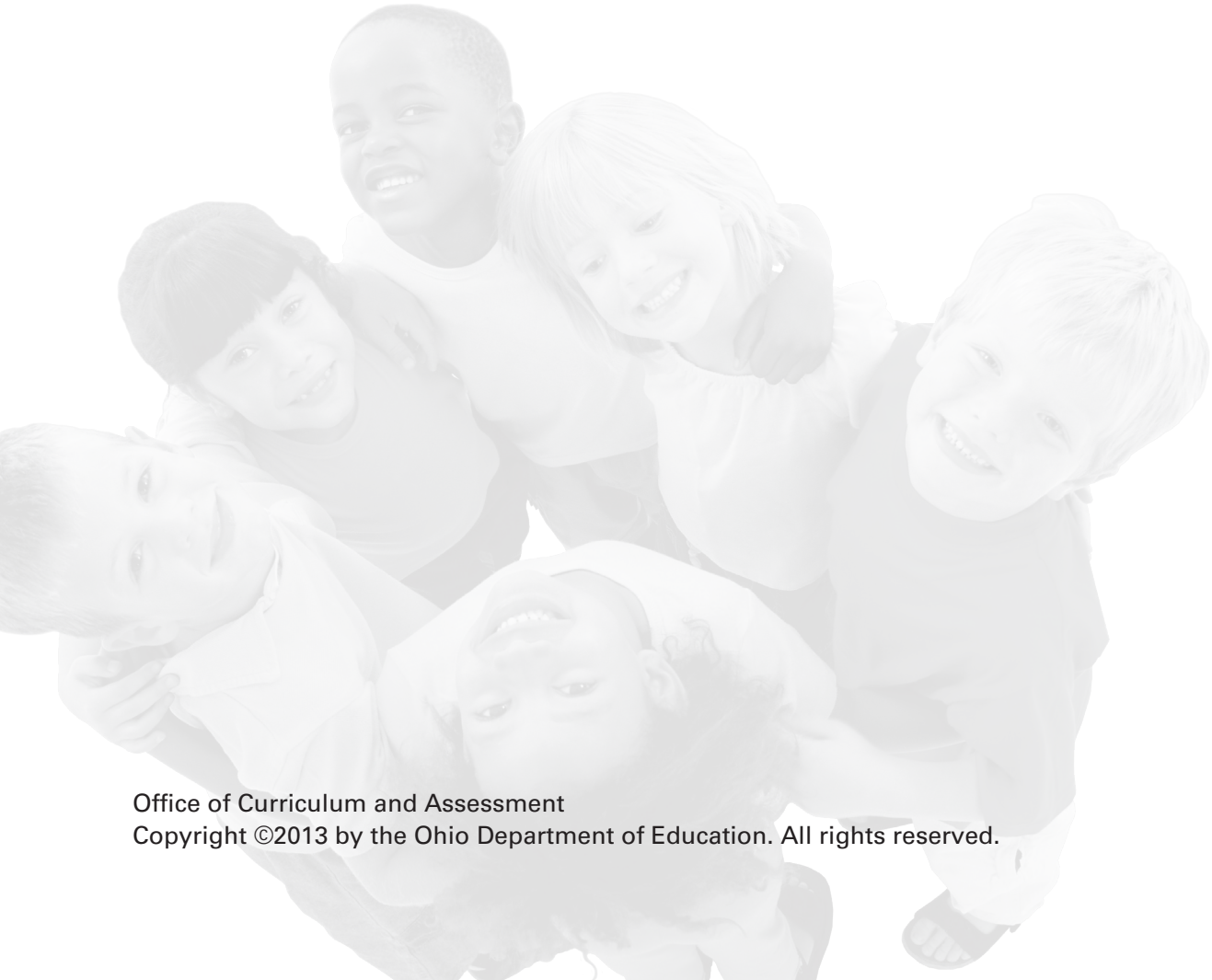

Office of Curriculum and Assessment

Copyright ©2013 by the Ohio Department of Education. All rights reserved.

The Ohio Department of Education does not discriminate on the basis of race, color, national origin, sex, religion, age, or disability in employment or the provision of services.

1. For each pair, circle the number that is less.

2	7
9	3
4	5
10	1

2. Write two: _____

3. Write the numbers 0 to 15 on these lines.

4.

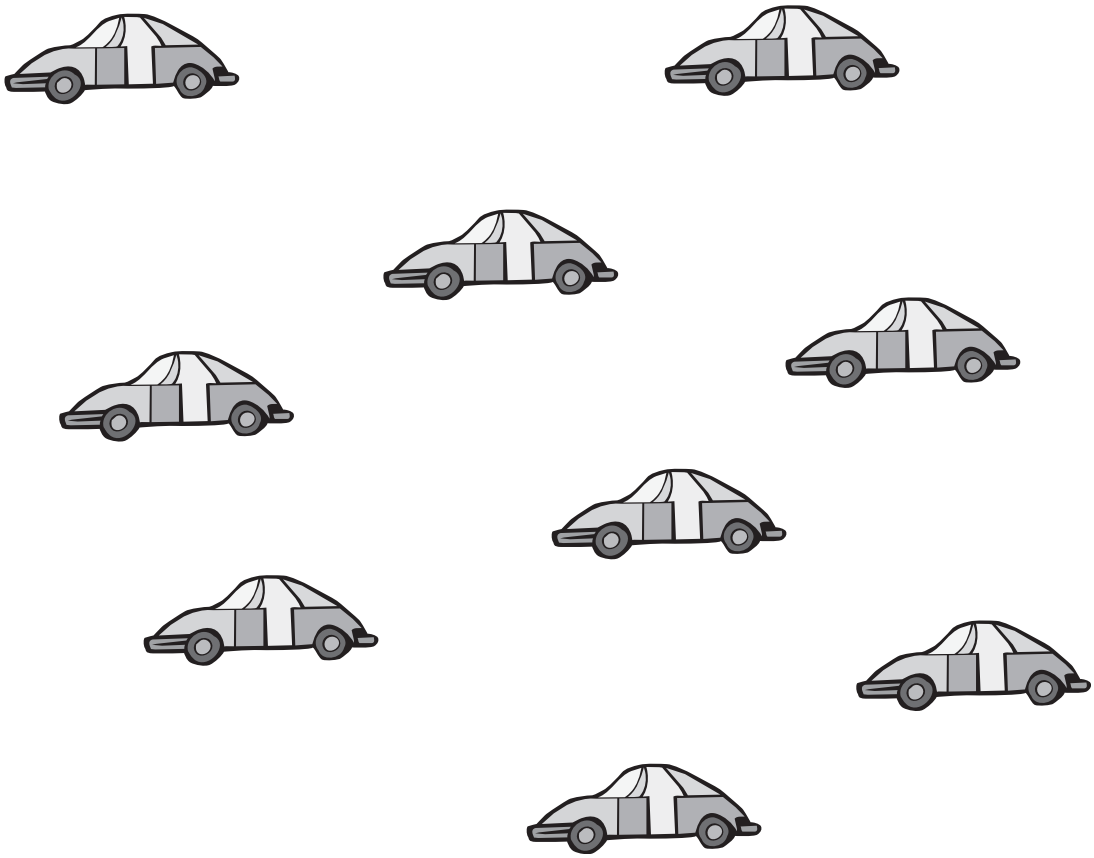

How many toy cars are shown above? _____

5. Solve this equation.

$$2 + 3 = \square$$

6. Here is a tree.

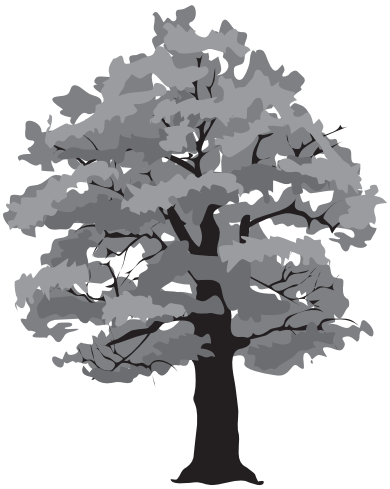

Here is a kite.

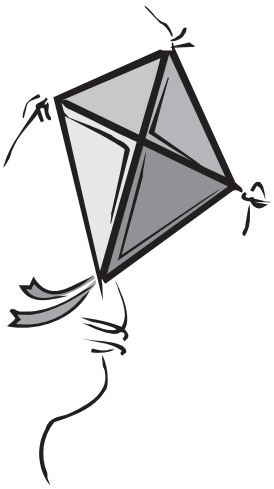

Circle the picture that shows the kite above the tree.

A.

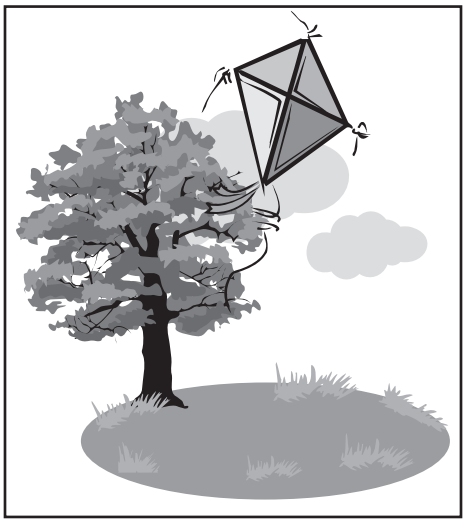

B.

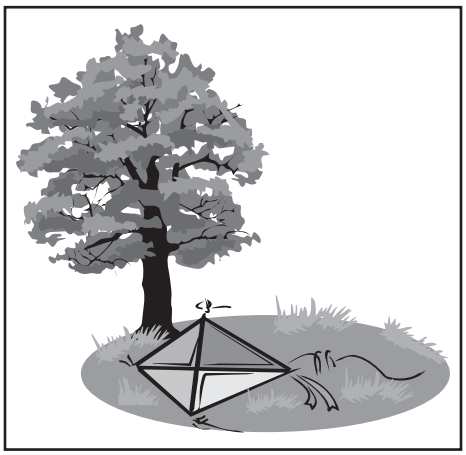

C.

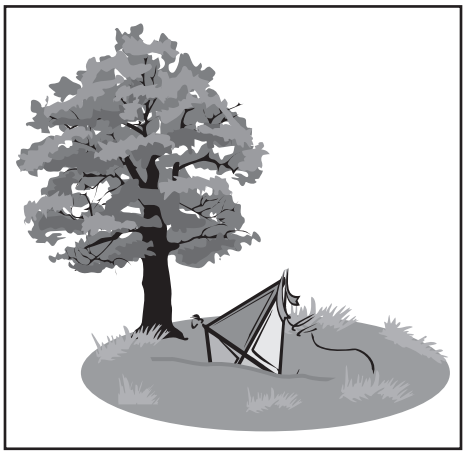

7. Here is part of a rectangle.

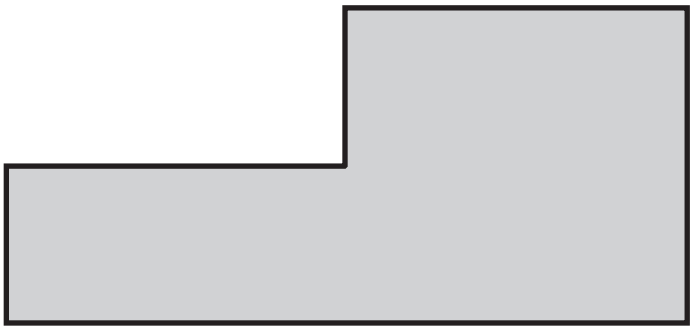

Circle the piece that completes the rectangle.

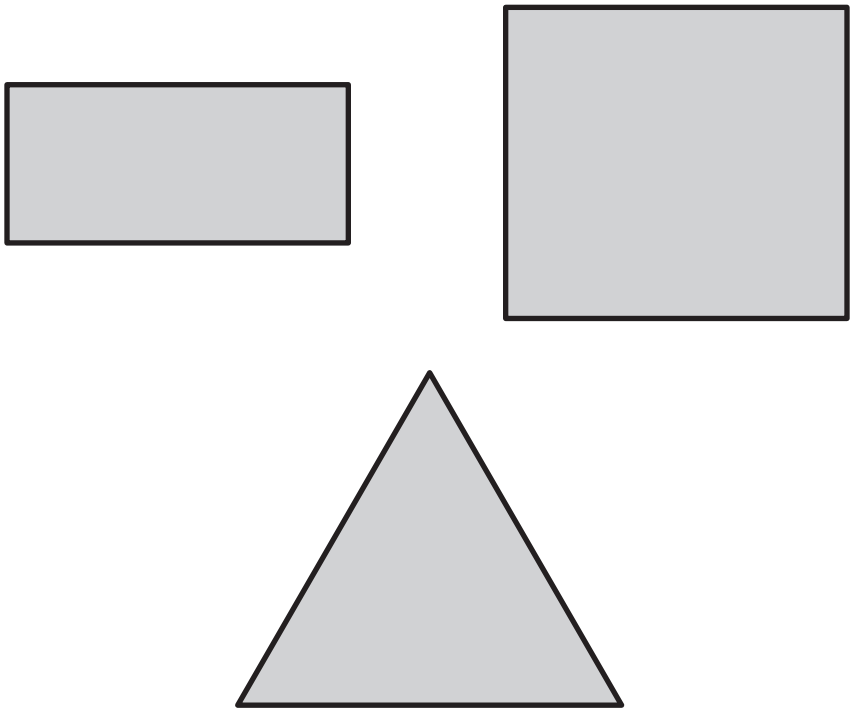

8. Solve this equation.

$$\square = 5 - 1$$

9.

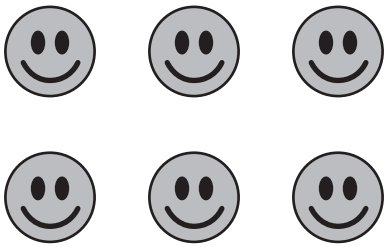

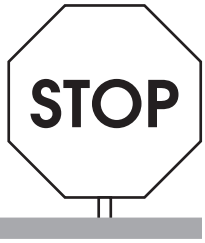

Jane has six stickers. She gave away 2 stickers. How many stickers does Jane have now?

Jane now has _____ stickers.

Show your work.